Cambridge International AS & A Level

Cambridge Assessment International Education
Cambridge International Advanced Subsidiary and Advanced Level

GEOGRAPHY **9696/21**

Paper 2 Core Human Geography **October/November 2019**

INSERT

1 hour 30 minutes

1080343972-I

READ THESE INSTRUCTIONS FIRST

This Insert contains all the resources referred to in the questions.

This document consists of **4** printed pages.

DC (ST/CT) 166698/4
© UCLES 2019

Cambridge Assessment International Education

[Turn over

https://xtremepape.rs/

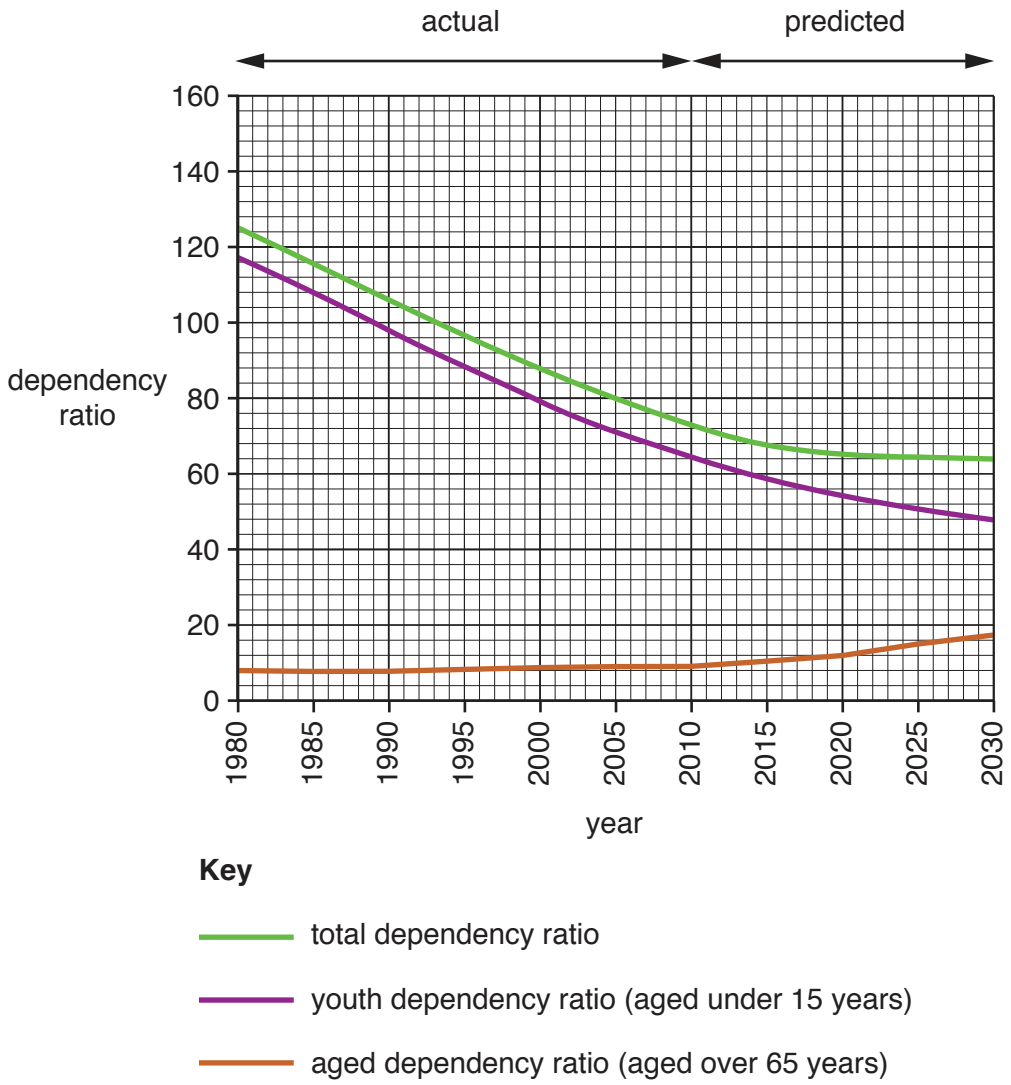

Fig. 1.1 for Question 1

Dependency ratios in Southeast Asia, 1980–2030

© UCLES 2019

https://xtremepape.rs/

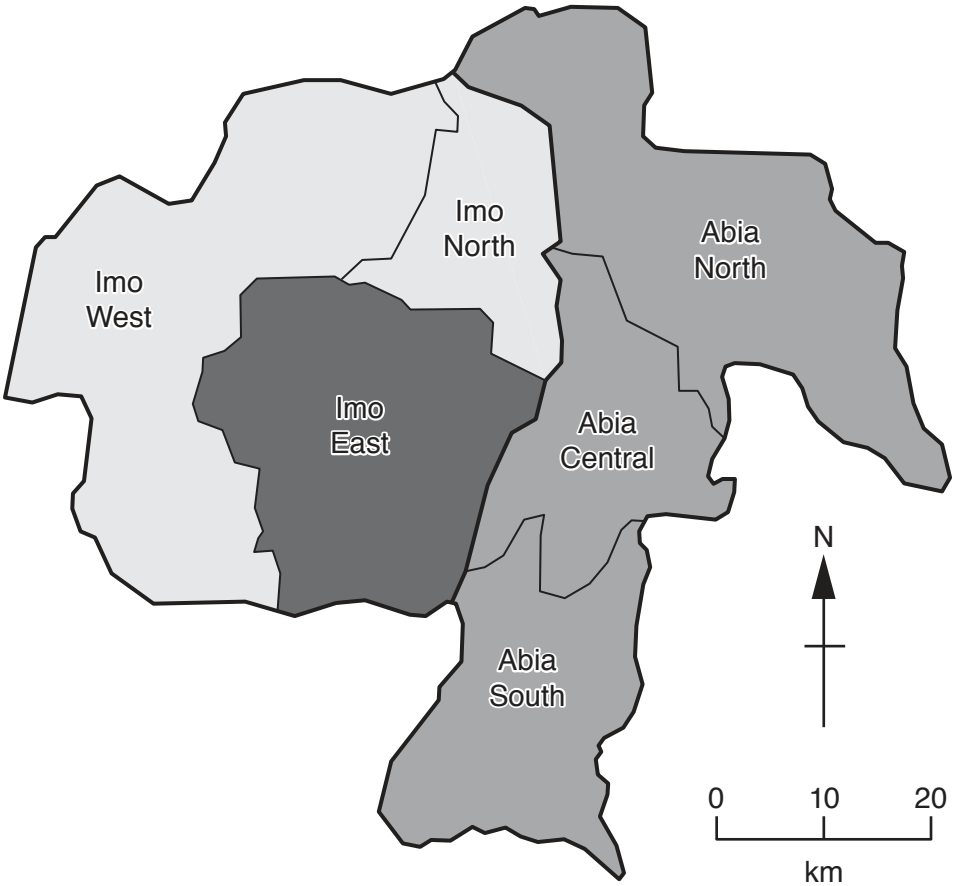

Fig. 2.1 for Question 2

Impacts of remittances* from rural-urban migrants on Imo and Abia, two states in Nigeria, an MIC in West Africa, 2012

*Remittances of money, cloth and food were measured.

Key

impact of remittances from rural-urban migrants

- high
- moderate
- low
- State boundary
- district boundary

https://xtremepape.rs/

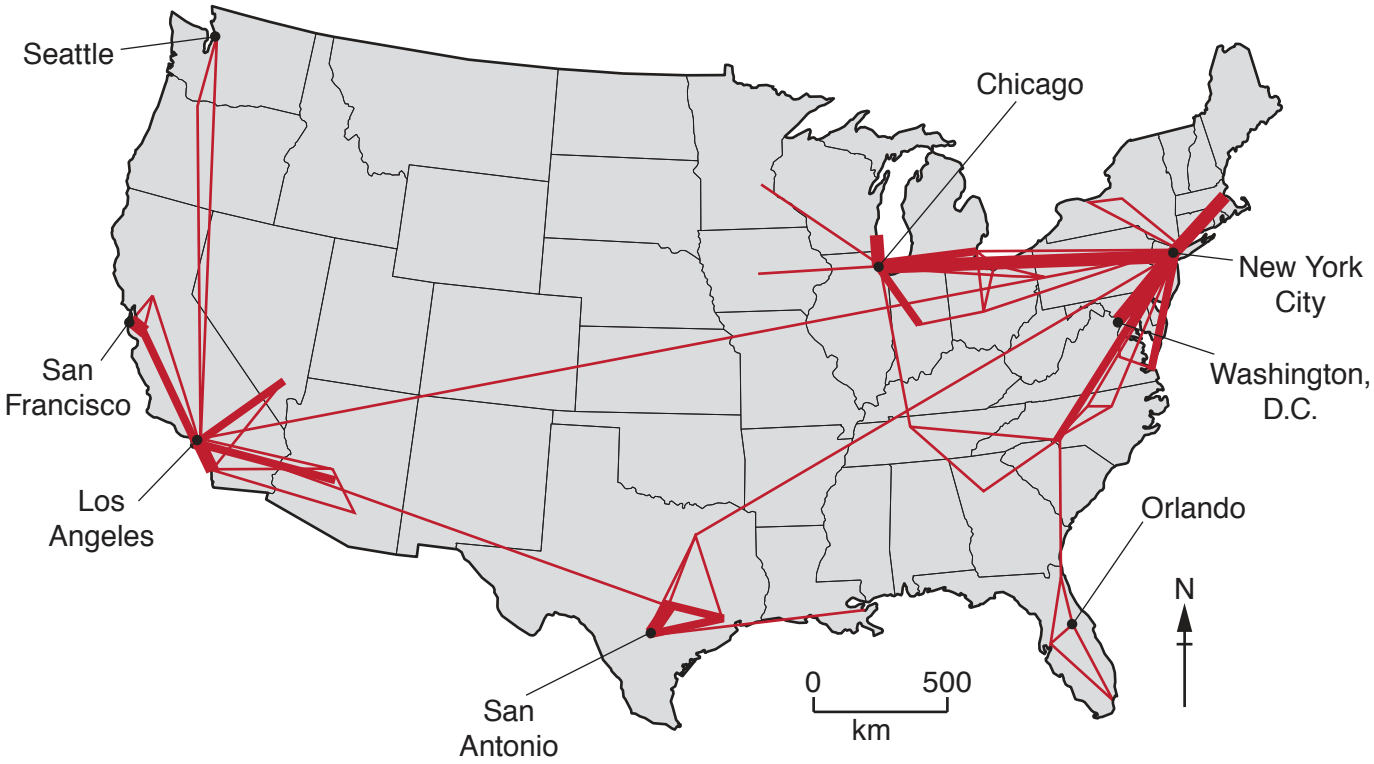

Fig. 3.1 for Question 3

Hierarchy of world cities in the USA, an HIC in North America, based on flows of people between cities

The greater the number, width and density of flow lines, the more important the world city.

Permission to reproduce items where third-party owned material protected by copyright is included has been sought and cleared where possible. Every reasonable effort has been made by the publisher (UCLES) to trace copyright holders, but if any items requiring clearance have unwittingly been included, the publisher will be pleased to make amends at the earliest possible opportunity.

To avoid the issue of disclosure of answer-related information to candidates, all copyright acknowledgements are reproduced online in the Cambridge Assessment International Education Copyright Acknowledgements Booklet. This is produced for each series of examinations and is freely available to download at www.cambridgeinternational.org after the live examination series.

Cambridge Assessment International Education is part of the Cambridge Assessment Group. Cambridge Assessment is the brand name of the University of Cambridge Local Examinations Syndicate (UCLES), which itself is a department of the University of Cambridge.

© UCLES 2019

https://xtremepape.rs/